Counting Practice
Write the Missing Number between 1-20!

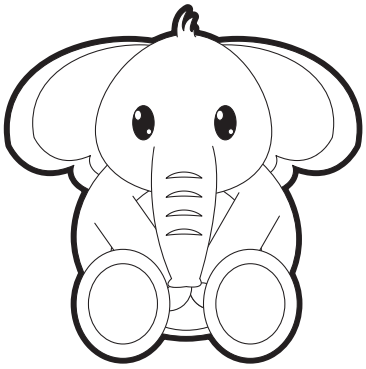

1	2	3		5
6		8		10
	12	13	14	
16		18		20

Wow! Your effort really shows!